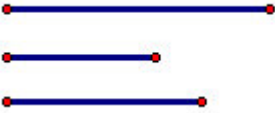
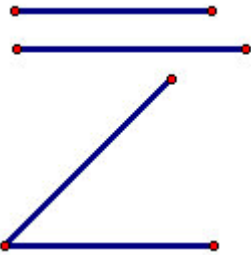
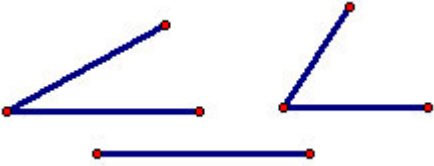
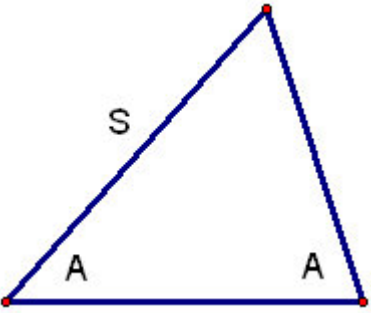




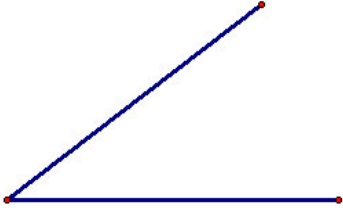



題目	作圖	作法
<p>SSS</p> 		
<p>SAS</p> 		
<p>ASA</p> 		
<p>AAS</p> 		
<p>RHS</p>  <p>提示:直角要自己畫喔</p>		
<p>中點 找出右圖線段的中點</p>		

<p>中垂線 找出右圖線段的中點</p>		
<p>垂直線 過 A 點畫垂直線</p>		
<p>角平分線</p>		
<p>畫一個正三角形</p>		
<p>畫一個 60°</p>		
<p>畫一個 90°</p>		
<p>畫一個 45°</p>		
<p>畫一個 120°</p>		